NAME _____

MUSIC THEORY FOR THE 21st-CENTURY CLASSROOM
UNIT 11
Practice Test

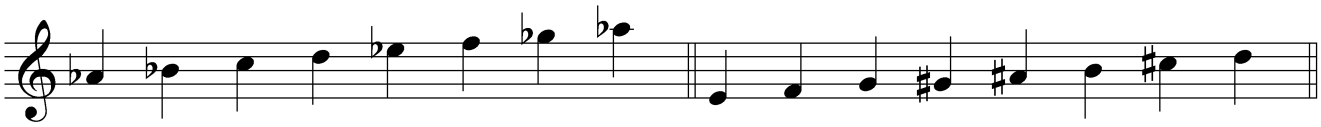

Section 1. Please name the following scales.

1. _____ 2. _____

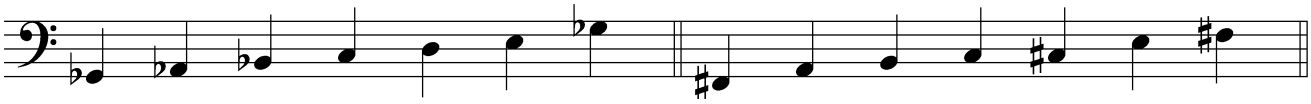

3. _____ 4. _____

Section 2. Please write the following scales.

1.

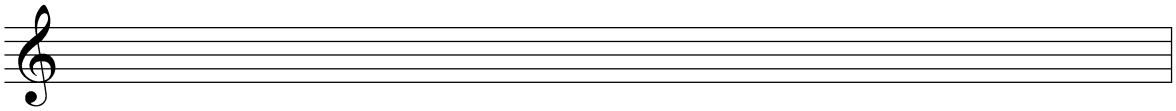

E♭ Lydian-Dominant

2.

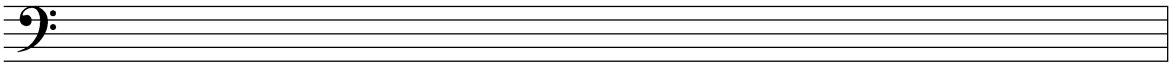

G Octatonic (HW)

3.

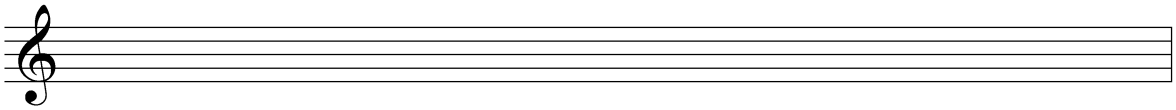

F Blues

NAME _____

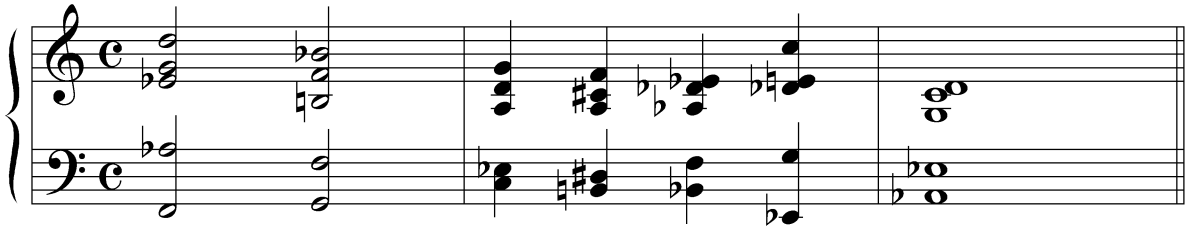

Section 3. Please analyze the following chords using lead-sheet symbols.

_____ _____ _____ _____ _____ _____ _____

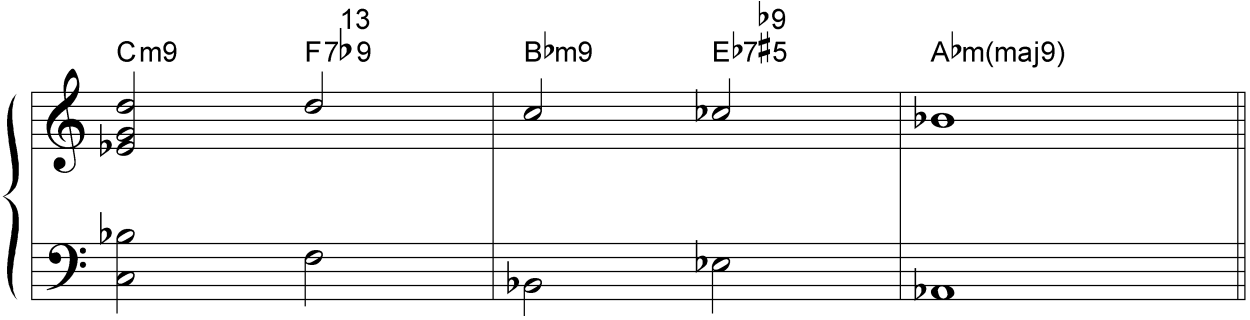

Section 4. Voice lead the following progression as smoothly as possible in five-part spread voicing.

Section 5. List the appropriate scale for each chord by writing the chord tones and filling in the gaps. Avoid consecutive half steps and augmented seconds.

1.

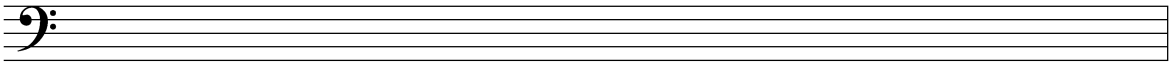

$G^{7(\sharp 11)}$; Scale: _____

2.

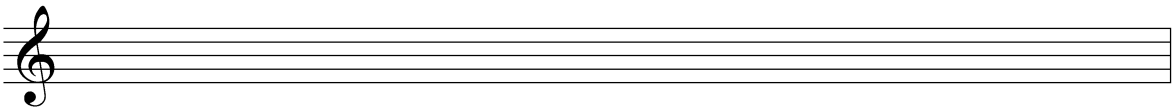

$C\sharp^{13(\sharp 11}{}_{\sharp 9)}$; Scale: _____

3.

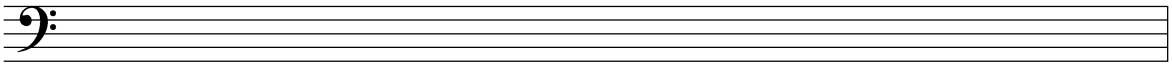

$Amin^{6}{}_{9}$; Scale: _____